Geopiano da 7 pioli	(7,k)	Quanti vertici tocca la figura	Quante figure uguali per usare tutti i pioli
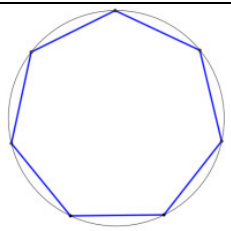	(7,1) (7,6)	7	1
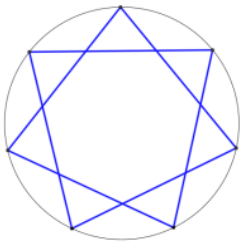	(7,2) (7,5)	7	1
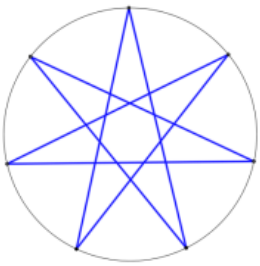	(7,3) (7,4)	7	1

Geopiano da 12 pioli	(12,k)	Quanti vertici tocca la figura	Quante figure uguali per usare tutti i pioli?
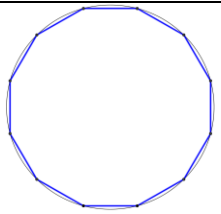	(12,1) (12,11)	12	1
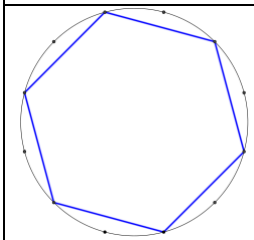	(12,2) (12,10)	6	2
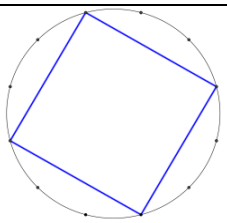	(12,3) (12,9)	4	3
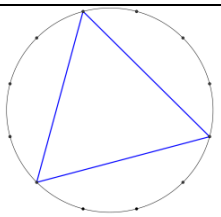	(12,4) (12,8)	3	4
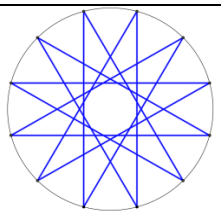	(12,5) (12,7)	12	1
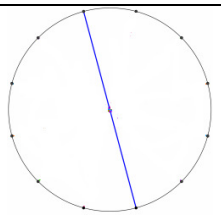	(12,6)	2	6

Geopiano da 11 pioli	(11,k)	Quanti vertici tocca la figura	Quante figure uguali per usare tutti i pioli?
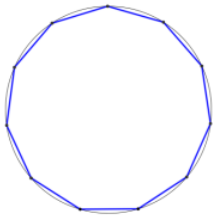	(11,1) (11,10)	11	1
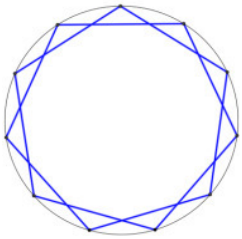	(11,2) (11,9)	11	1
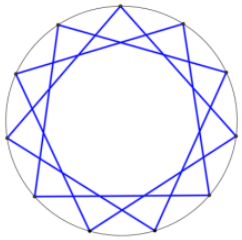	(11,3) (11,8)	11	1
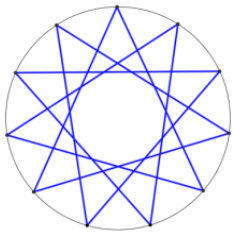	(11,4) (11,7)	11	1
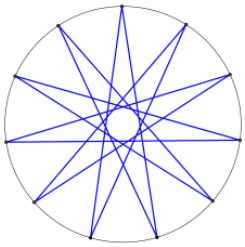	(11,5) (11,6)	11	1

Geopiano da 15 pioli	(15,k)	Quanti vertici tocca la figura	Quante figure uguali per usare tutti i pioli?
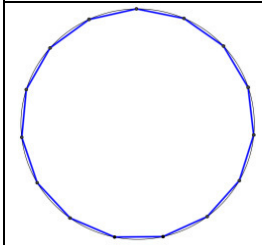	(15,1) (15,14)	15	1
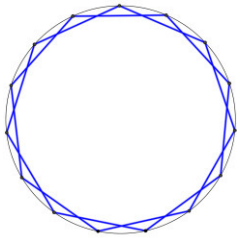	(15,2) (15,13)	15	1
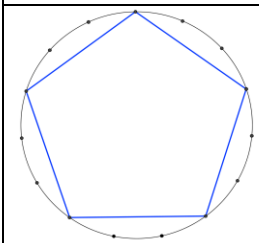	(15,3) (15,12)	5	3
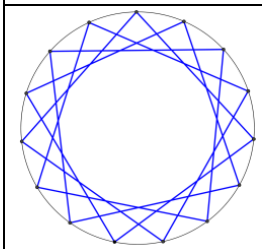	(15,4) (15,11)	15	1
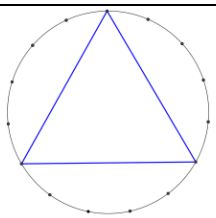	(15,5) (15,10)	3	5
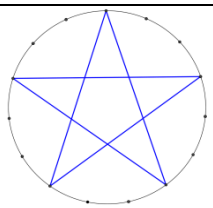	(15,6) (15,9)	5	3
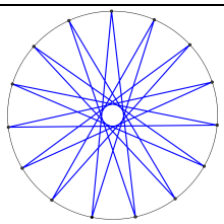	(15,7) (15,8)	15	1